No. of Printed Pages : 5

BAR-024

BACHELOR OF ARCHITECTURE (B.Arch.)

00426

Term-End Examination

June, 2015

BAR-024 : THEORY OF STRUCTURES – III

Time : 3 hours *Maximum Marks : 70*

Note : *Question no. **1** is **compulsory**. Answer any **four** questions from the remaining. Use of scientific calculator is permitted. All questions carry equal marks.*

1. Choose the most appropriate options in questions (a) to (g) given below. *7×2=14*

(a) For a plane structure, the number of equations for static equilibrium is

(i) 2

(ii) 3

(iii) 4

(iv) 6

(b) Intensity of a UDL, covering full span of a simply supported beam of 10 m length, to produce maximum BM equal to the maximum BM produced by a 100 N, concentrated load applied at the centre of the beam, is

(i) 2 N/m

(ii) 20 N/m

(iii) 10 N/m

(iv) 5 N/m

(c) The point where the mass of an object may be taken to be concentrated is

(i) its thickest part

(ii) support

(iii) hinge

(iv) centre of gravity

(d) Which of the following may be considered as a composite material ?

(i) Steel

(ii) Timber

(iii) Stone

(iv) Reinforced concrete

(e) Euler's theory may be applied to

(i) Short columns

(ii) Pedestals

(iii) Long columns

(iv) Both long and short columns

(f) In the case of pure bending in a beam

(i) Shear force is constant

(ii) Shear force is maximum

(iii) Shear force does not change its sign

(iv) Shear force is zero

(g) Buckling load for a column is calculated when the column is

(i) in a stable condition

(ii) in an unstable condition

(iii) in a neutral condition

(iv) in a broken or failed condition

2. (a) Discuss briefly the advantages of using composite sections in structural members. 7

(b) Write the basic equation of pure bending explaining various terms. 7

3.

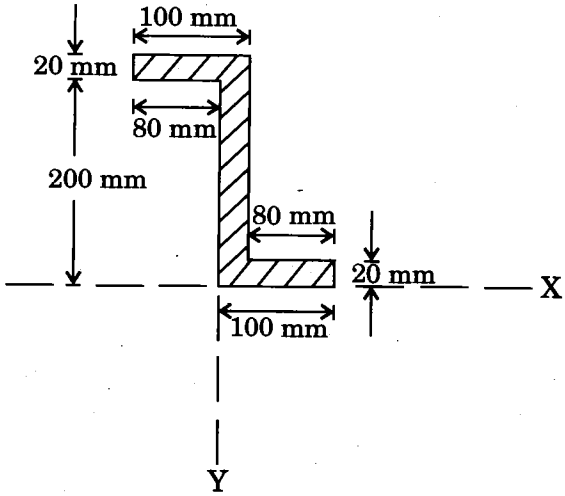

Figure 1

Locate the centroid of the area shown in Figure 1 below, with respect to the axes shown. *14*

4.

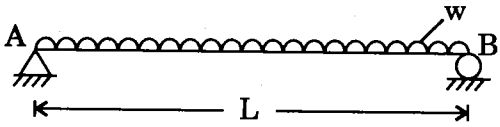

Figure 2

(a) Draw SFD and BMD for the beam shown in Figure 2. *7*

(b) Discuss how end conditions affect the buckling load of a column. *7*

5. (a) What do you understand by 'moment of inertia' ? Discuss briefly. *7*

(b) Write the various steps of 'Method of joints', used for analysing plane trusses. *7*

6. (a) What are those factors on which deflection at a point in a beam depends ? Discuss briefly. 7

(b)

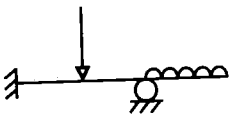

Figure 3

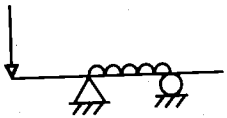

Figure 4

Draw deflected shape for the beam shown in Figure 3 and Figure 4. 7

7. Write short notes on any ***four*** of the following topics : $4 \times 3\frac{1}{2} = 14$

(a) Space structures

(b) Coplanar forces

(c) Funicular polygon

(d) Ductility and its advantages

(e) Types of trusses

———