No. of Printed Pages : 7

BFW-051

B.Sc. IN LEATHER GOODS AND ACCESSORIES DESIGN (BSCLGAD)

00086

Term-End Examination

June, 2016

BFW-051 : GEOMETRIC CONSTRUCTION

Time : 3 hours *Maximum Marks : 70*

Note : *(i) All questions of Section A are **compulsory** to answer.*

*(ii) Answer any **four** questions from Section B.*

*(iii) Answer any **one** question from Section C.*

SECTION A

1. Write short notes with illustrations : *5×4=20*

(a) Line

(b) Point

(c) Circle

(d) Angle

(e) Polygon

2. Select the correct answer from the given four alternatives : *5×2=10*

(a) In a circle, how many centres are possible ?

(i) 0

(ii) 1

(iii) 2

(iv) 3

(b) Golden Spiral is prominent in which of the following painting forms ?

(i)

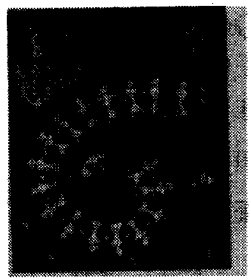

(ii)

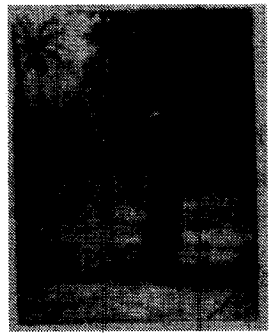

(iii)

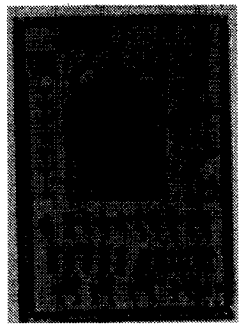

(iv)

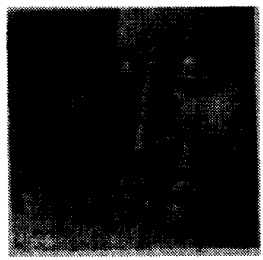

(c) Uses of geometric principles are seen in which of the following examples ?

(i) 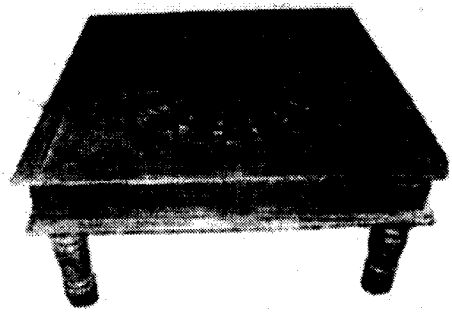

(ii) 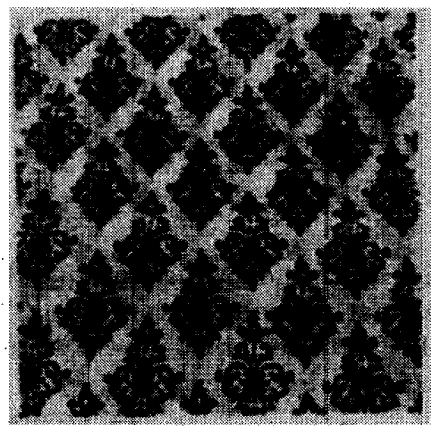

(iii) 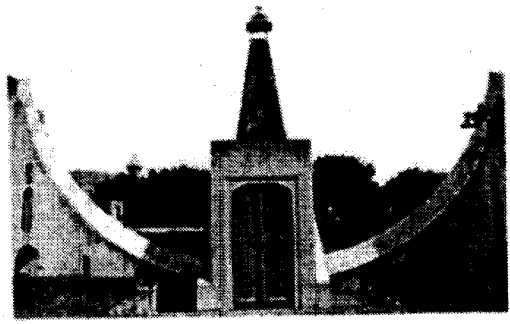

(iv) All are correct

(d) Which of the following platonic nets will construct an icosahedron ?

(i) 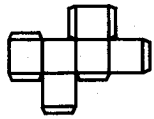

(ii) 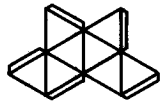

(iii) 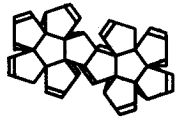

(iv) 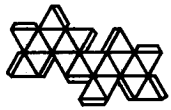

(e)

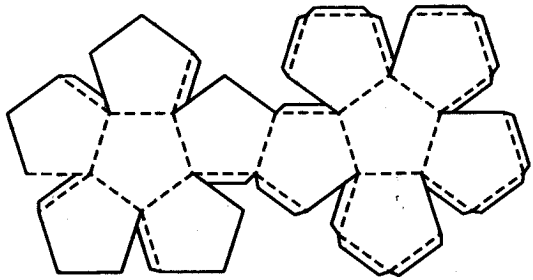

Which of the following line qualities in the given net drawing is indicating "half cut", while you perform paper sheet cutting exercise ?

(i) All external solid lines

(ii) All dotted internal lines

(iii) Both are true

(iv) All are incorrect

3. Identify the *True* and *False* statements : *5×2=10*

(a) Total number of platonic solids are 11.

(b) Icosidodecahedron is possible to make in a classroom.

(c) Archimedean solids were first conceptualized by geometric experts from Africa.

(d) A line segment is a composition of points.

(e) Plastic scales are more accurate than steel scales.

SECTION B

4. Why is a wooden scale not recommended to use in a geometry classroom ? *5*

5. Write the names of all platonic solids. *5*

6. Bisect a line segment of 8 cm. Line name is AB. *5*

7. Draw a parallel line, by using arch method. Length of the base line XY is 10 cm and the space between both parallel lines should be 2 cm. *5*

8. What do you understand by duals ? *5*

SECTION C

9. What do you understand by tessellations ? Write about regular, semi-regular and demi-regular types and elaborate with illustrations. *10*

10. Discuss Archimedean solids. *10*

11. Differentiate between 2-D and 3-D geometry and elaborate with the help of suitable examples. *10*
